Eureka Math™

Grade K

Lessons

5-8

Name _____ Date _____

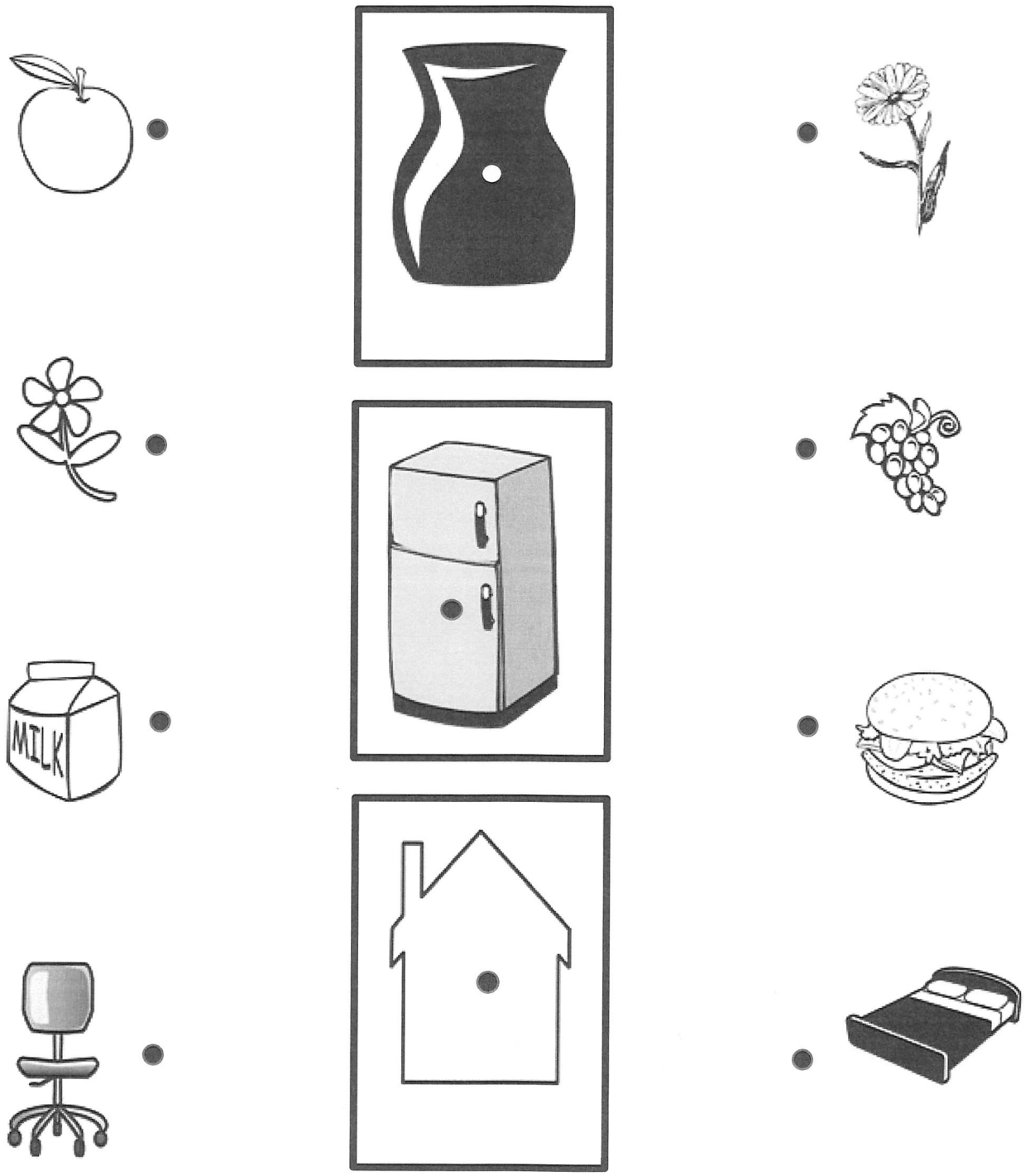

Draw a line with your ruler to show where each thing belongs.

©2016 Great Minds. eureka-math.org

Name _____ Date _____

Use the cutouts. Glue the pictures to show where each belongs. Tell an adult how many are in each place.

Library

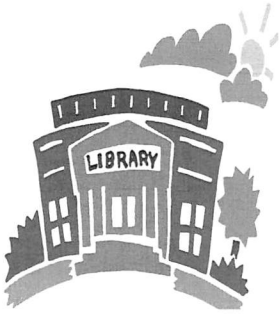

School

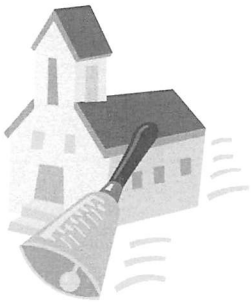

Grocery Store

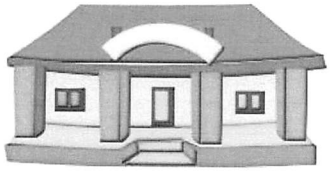

©2016 Great Minds. eureka-math.org

Homework Cutouts

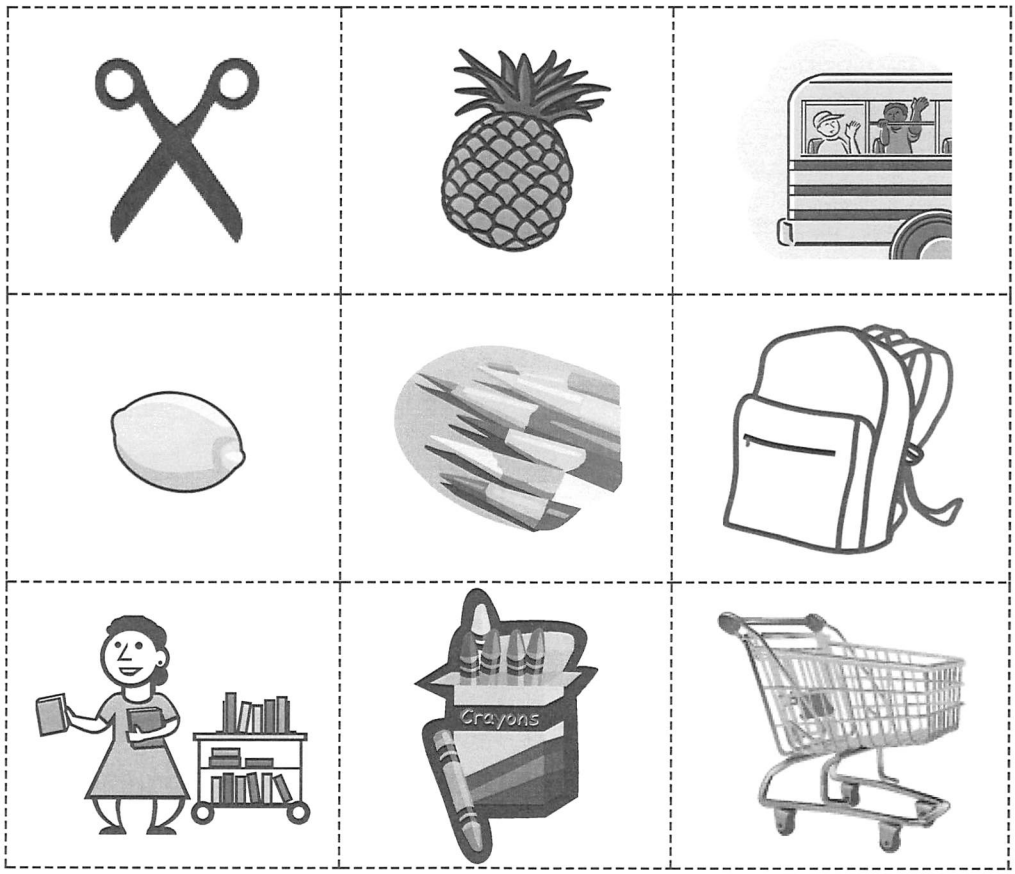

©2016 Great Minds. eureka-math.org

Name _____ Date _____

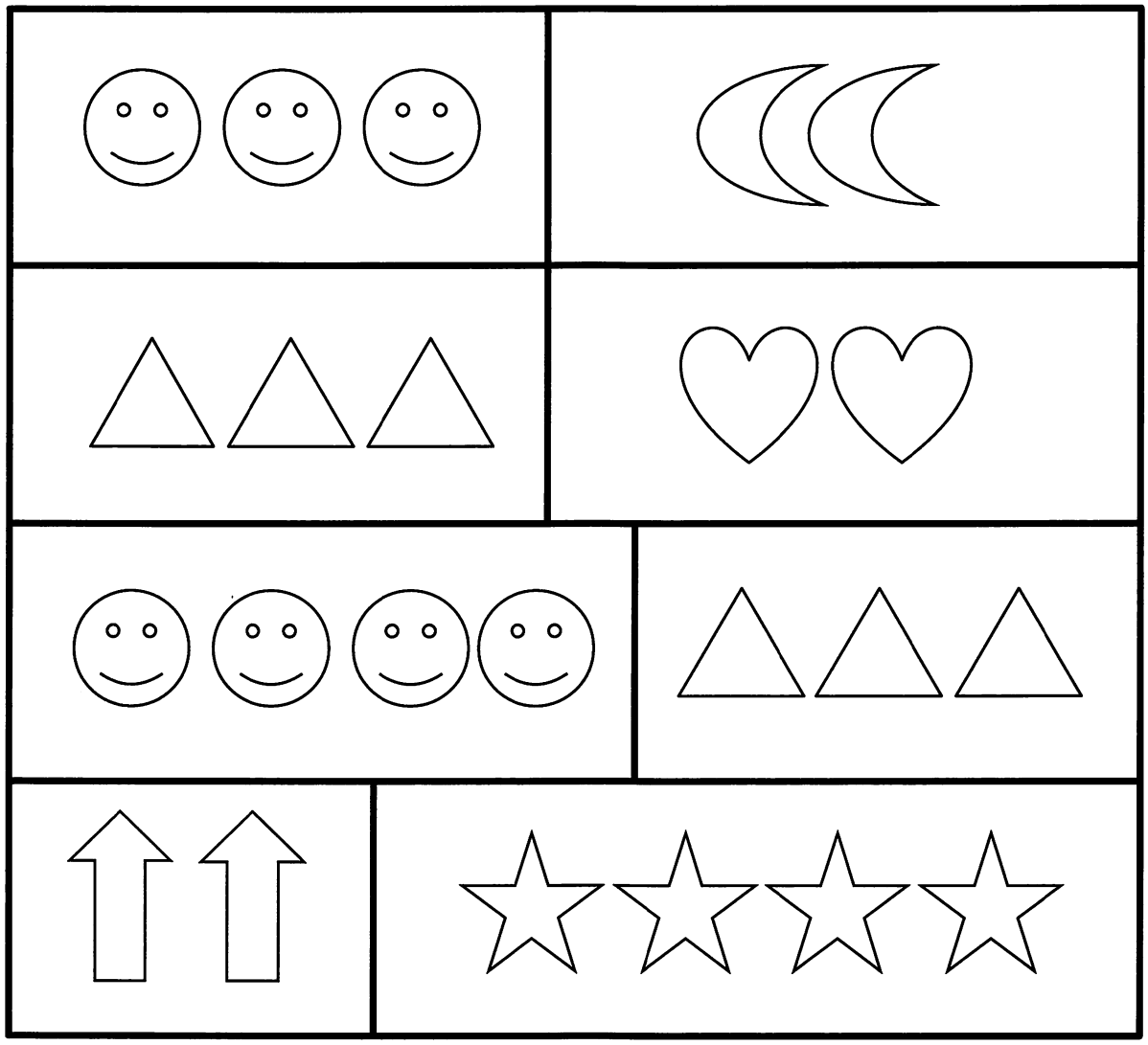

Count and color.

2	3	4
red	blue	orange

©2016 Great Minds. eureka-math.org

Name _____ Date _____

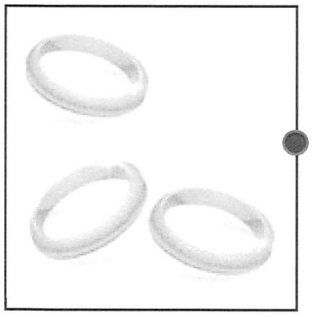

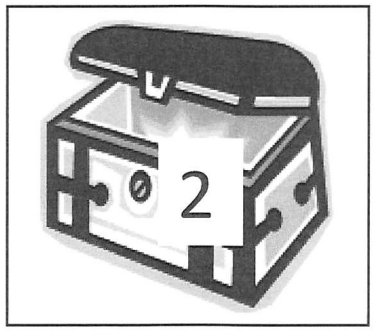

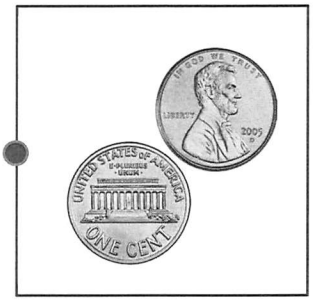

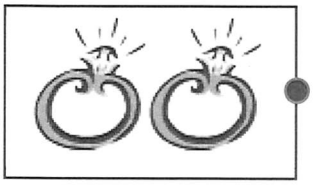

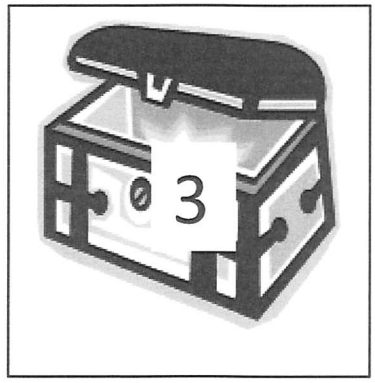

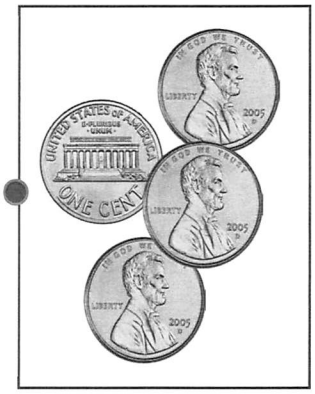

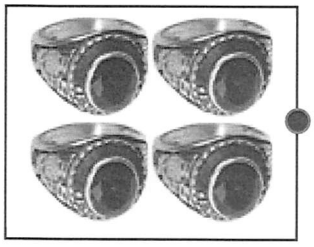

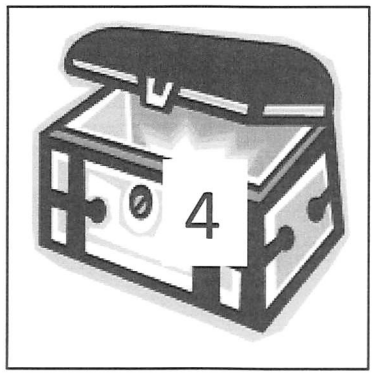

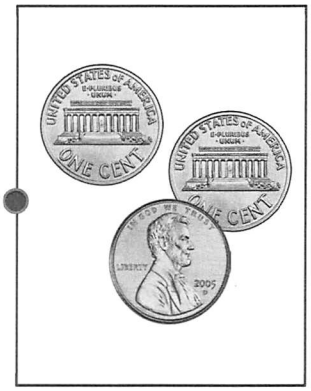

Draw lines to put the treasures in the boxes.

©2016 Great Minds. eureka-math.org

Name _____ Date _____

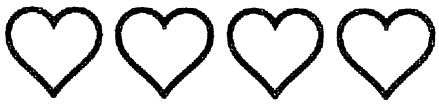

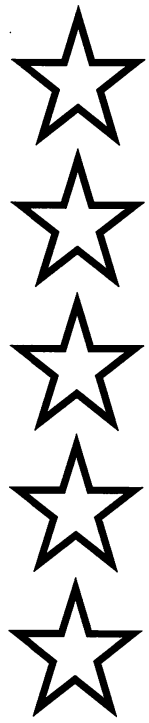

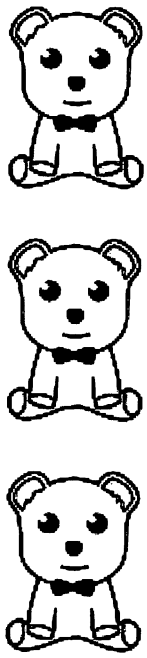

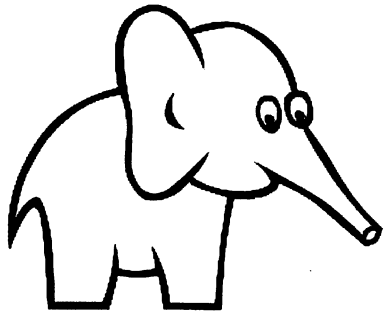

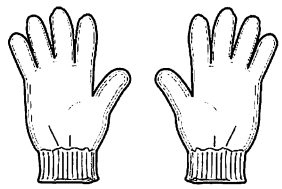

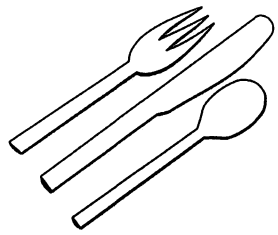

Count and color.

1	2	3	4	5
black	blue	brown	red	yellow

©2016 Great Minds. eureka-math.org

Name _____ Date _____

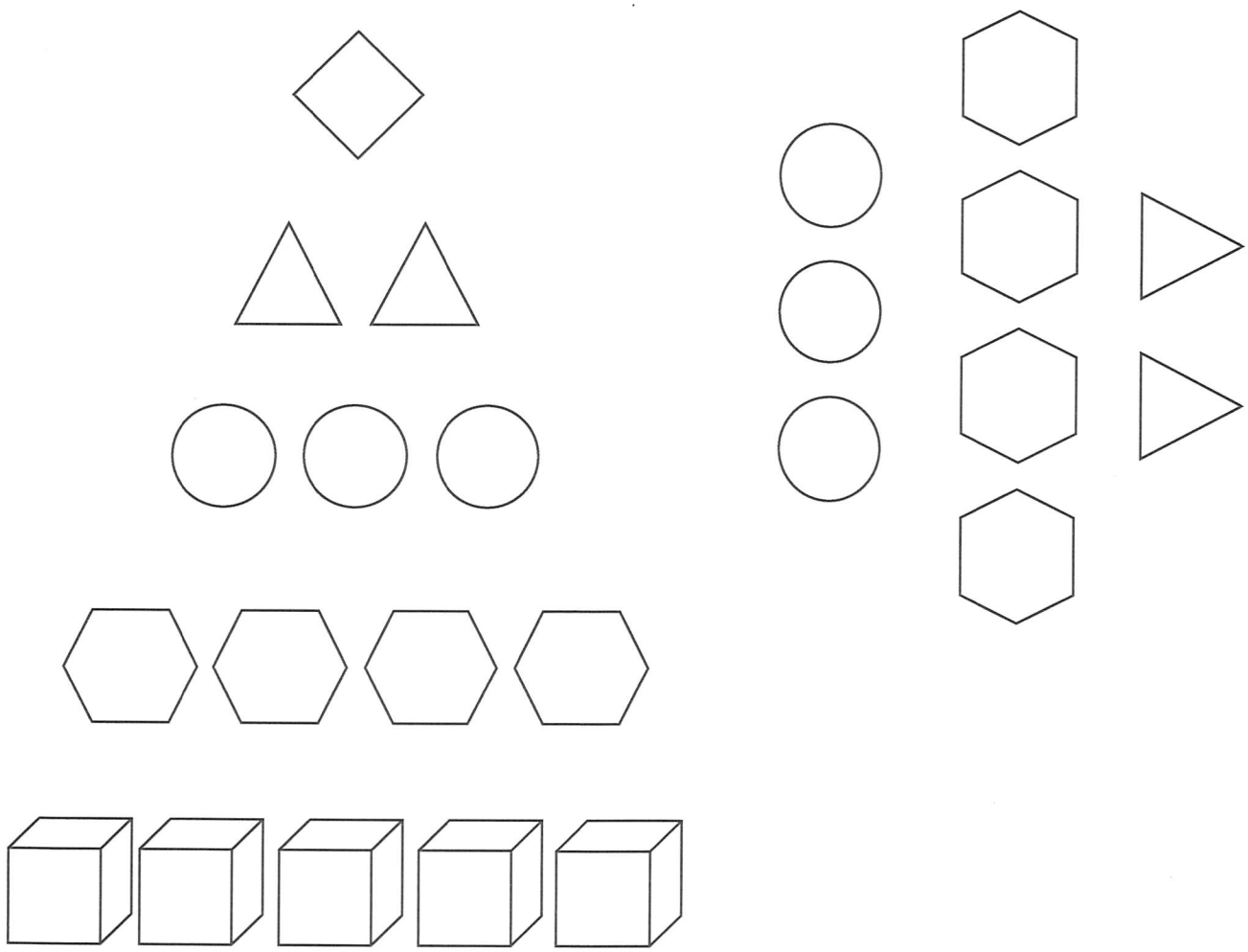

Count and color.

1	2	3	4	5
Black	Blue	Brown	Red	Yellow

©2016 Great Minds. eureka-math.org

Name _____ Date _____

Count the objects. Circle the correct number.

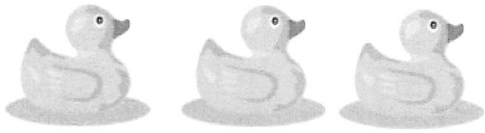

1 2 3

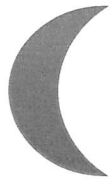

1 2 3

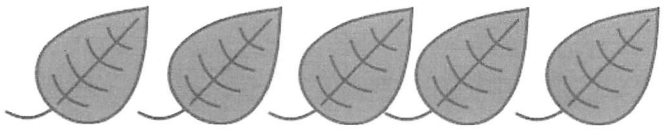

3 4 5

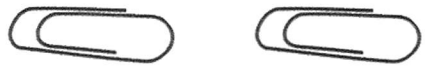

2 3 4

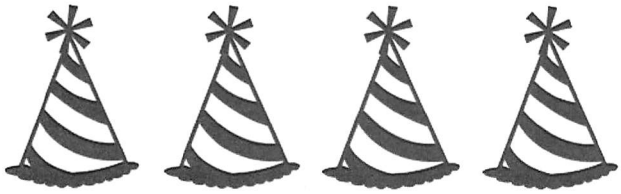

4 3 2

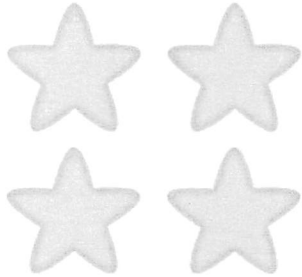

5 4 1

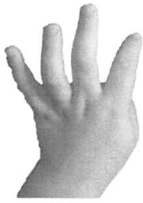

4 3 2

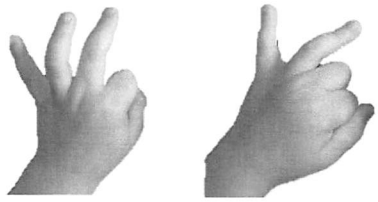

5 4 1

©2016 Great Minds. eureka-math.org

Name _____ Date _____

Count. Circle the number that tells how many dots in all.

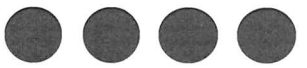	4	5
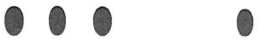	4	5
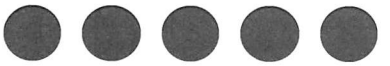	4	5
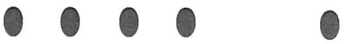	4	5
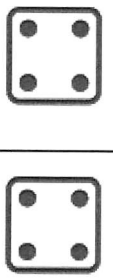	4	5
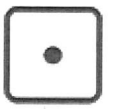	4	5
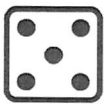	4	5

©2016 Great Minds. eureka-math.org